Name:_____

Student number:_____

CTB2310
AESB2330

ANSWER BOOK

DELFT UNIVERSITY OF TECHNOLOGY

Faculty of Civil Engineering and Geosciences

Soil Mechanics

CTB2310 / AESB2330

BSc EXAMINATION 2016

THIRD PERIOD

DATE: 12 APRIL 2016 TIME: 13.30 – 16.30

Answer ALL Questions
(Note that the questions carry unequal marks)

Other instructions
Write your name and student number on each sheet

Clearly identify the answer in the answer box

Name:_____

Student number:_____

CTB2310
AESB2330

Question No.	Workings	Answer
1a		

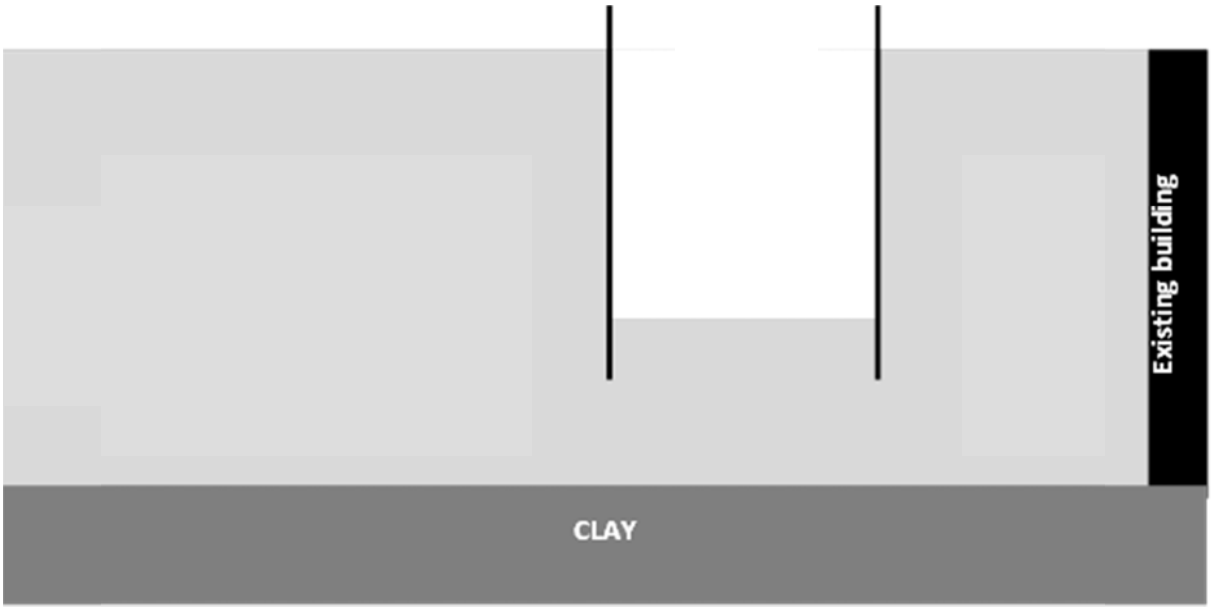

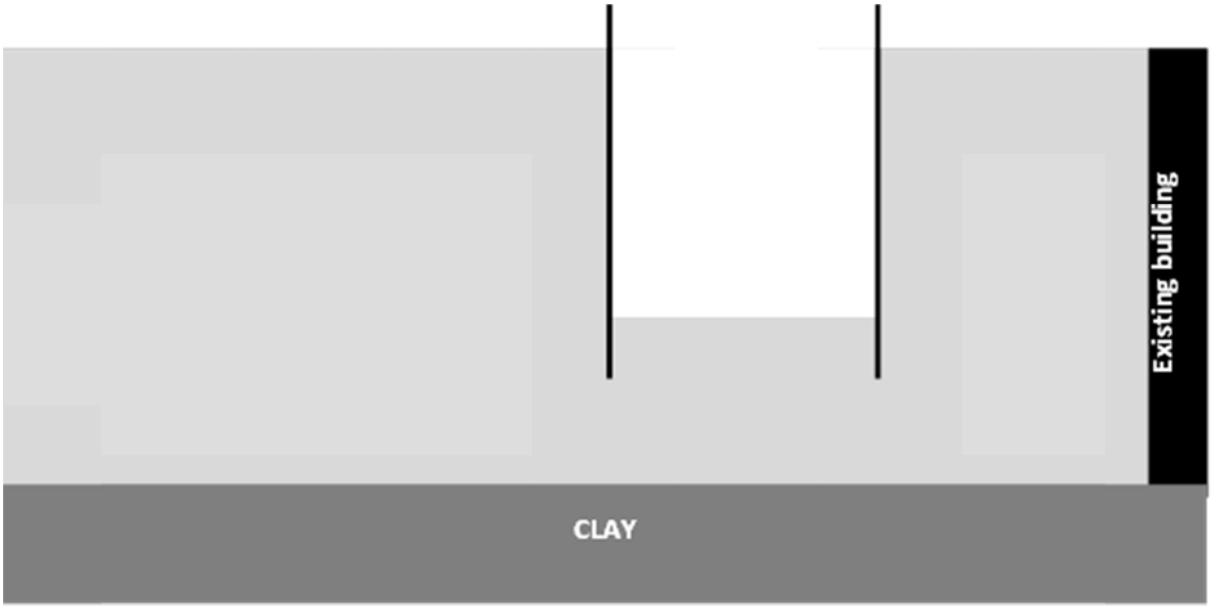

1b	Use either of the figures below. Identify which figure you would like to be marked.

1c		
1d		

Question No.	Workings	Answer
2a	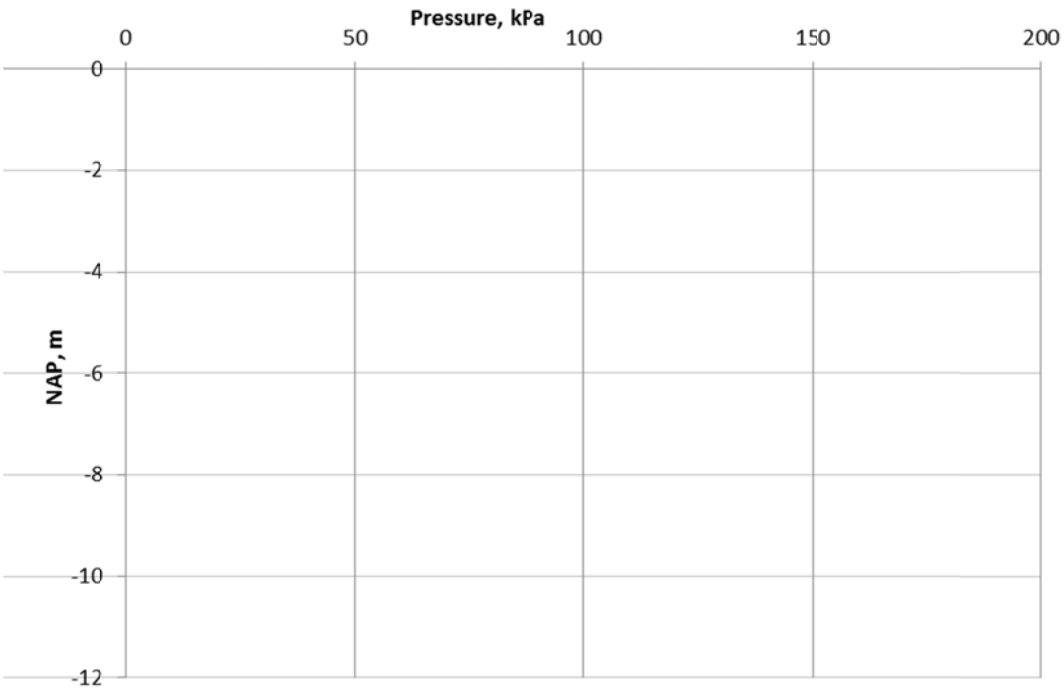	

2b		
2c		

2d	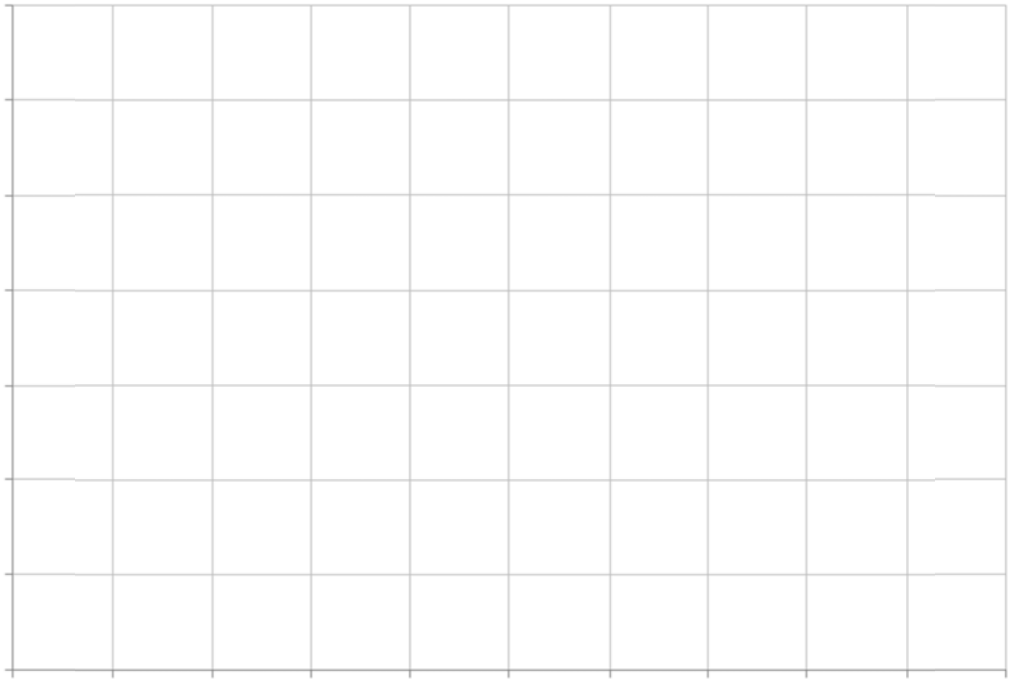

Name:_____

Student number:_____

CTB2310
AESB2330

Question No.	Workings	Answer
3a		
3b		

3b (cont.)		
3c		

Name:_____

Student number:_____

CTB2310
AESB2330

Question No.	Workings	Answer
4a		
4b		

4c		